Corporación Educacional Colegio "Sao Paulo"
Placilla 333, Estación Central
Unidad Técnico Pedagógica

Asignatura: Pensamiento matemático
Profesor: Camila Contreras
Curso: NT1/PRE-KINDER

Taller N 18 Pensamiento matemático.
Números.

NOMBRE:
FECHA:

- Colorea los círculos para representar el número que aparece en la izquierda.

1	○ ○ ○ ○ ○ ○ ○ ○
2	○ ○ ○ ○ ○ ○ ○ ○
3	○ ○ ○ ○ ○ ○ ○ ○
4	○ ○ ○ ○ ○ ○ ○ ○
5	○ ○ ○ ○ ○ ○ ○ ○
6	○ ○ ○ ○ ○ ○ ○ ○
7	○ ○ ○ ○ ○ ○ ○ ○
8	○ ○ ○ ○ ○ ○ ○ ○

- Completa los siguientes trazos de números y escríbelos en las casillas en blanco.

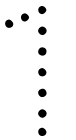	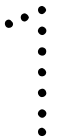	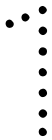		
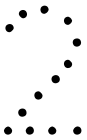	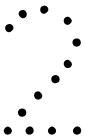	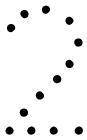		
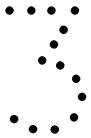	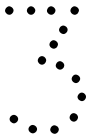	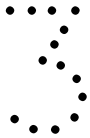		
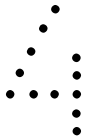	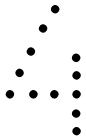	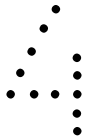		
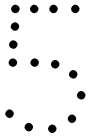	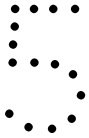	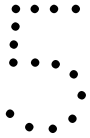		
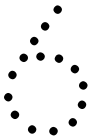	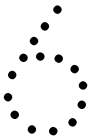	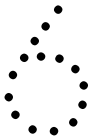		
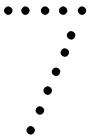	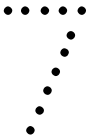	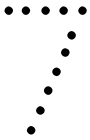		
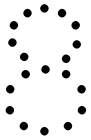	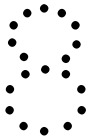	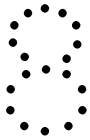		

- Cuenta los objetos y escribe la cantidad que corresponda en cada casilla.

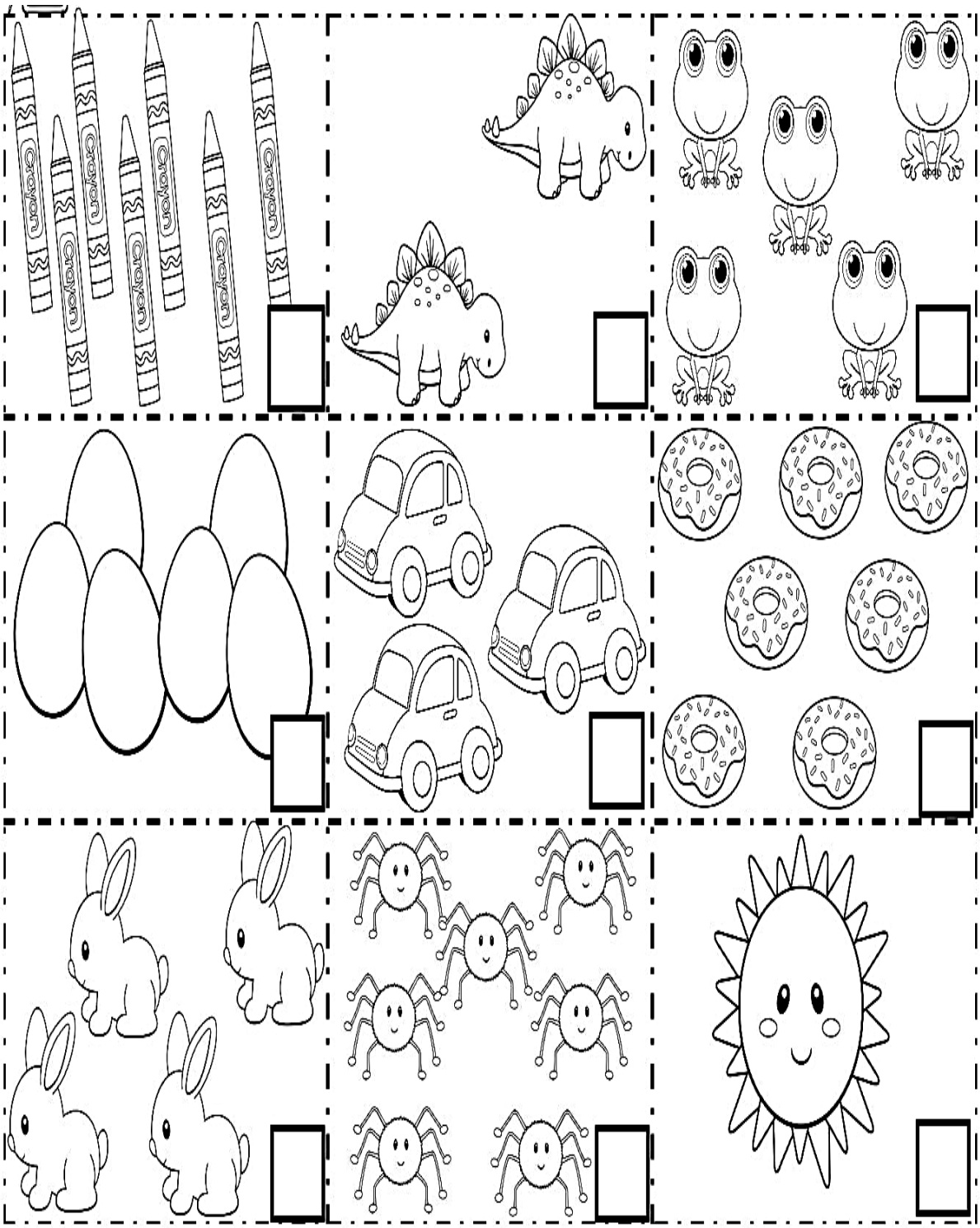

- Encuentra el numero que representa la cantidad de objetos.

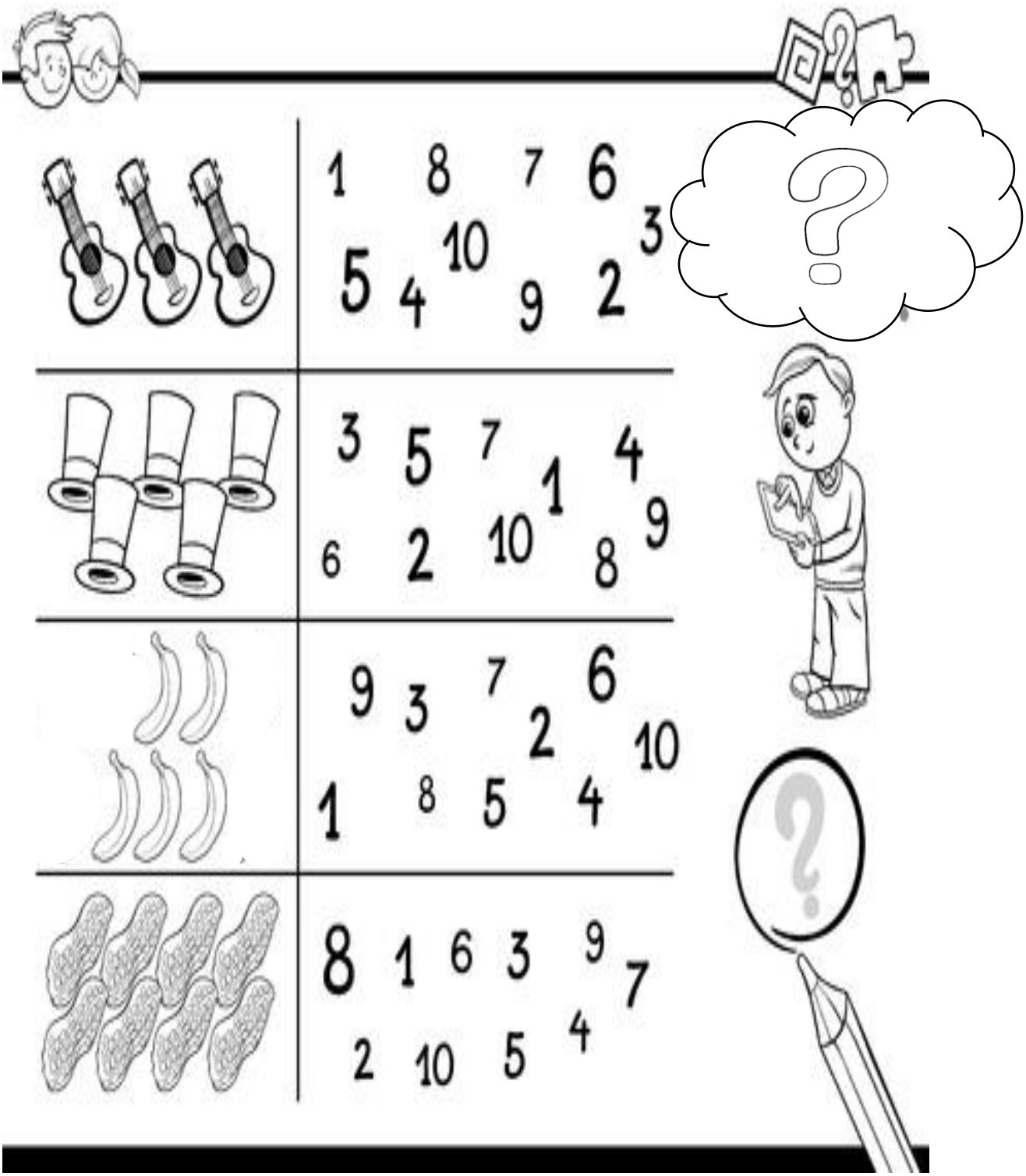